Nume: _____

Data: _____

Înțelegerea operației de înmulțire

Observă modelul. Completează operația ilustrată în grila de deasupra acesteia.

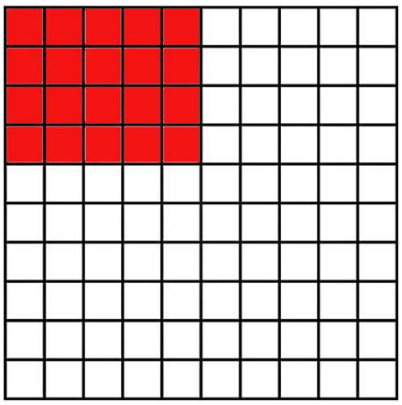

5 × 4 = 20

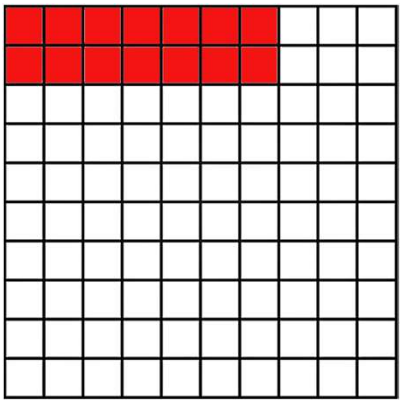

☐ × ☐ = ☐

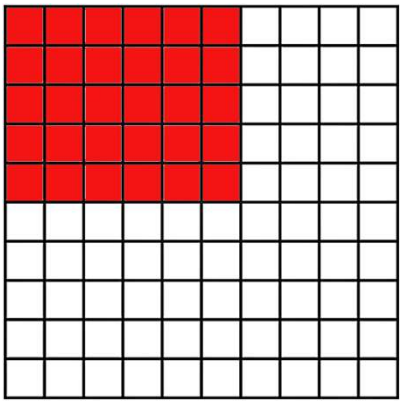

☐ × ☐ = ☐

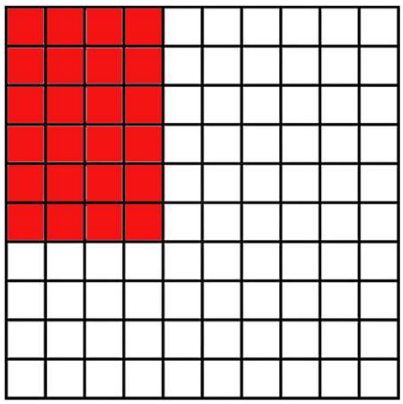

☐ × ☐ = ☐

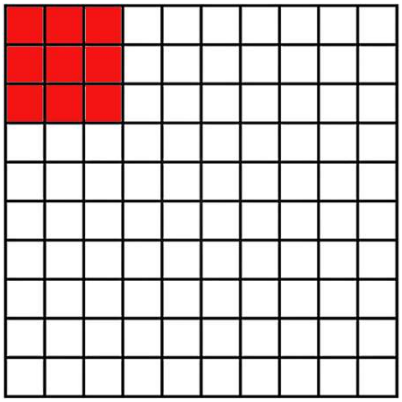

☐ × ☐ = ☐

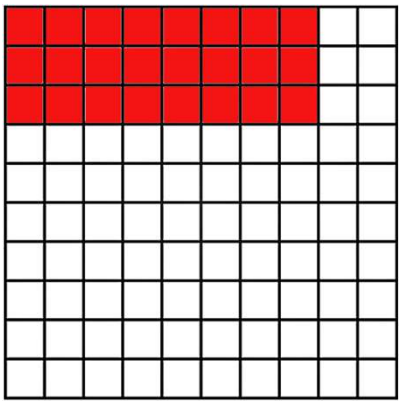

☐ × ☐ = ☐